Comparing Area and Perimeter:

Use centimeter blocks to measure the perimeter and area of each of the following and record your answers.

1.

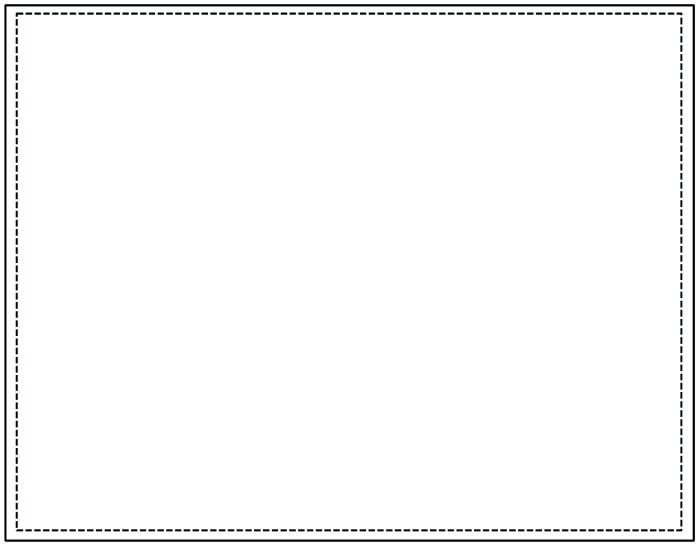

Perimeter: _____ **Area =** _____

2.

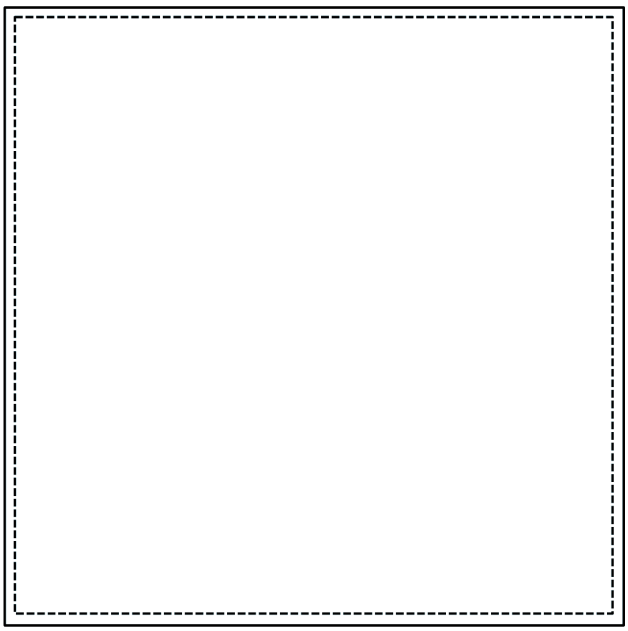

Perimeter: _____ **Area =** _____

© www.MathGeekMama.com

3.

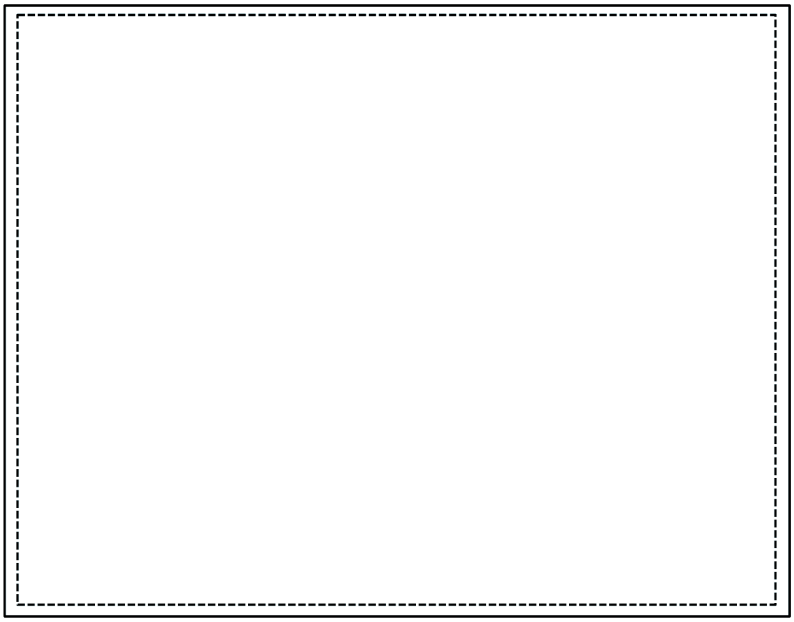

Perimeter: _____ Area = _____

4.

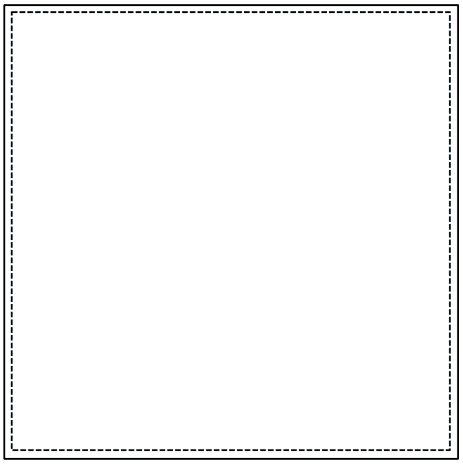

Perimeter: _____ Area = _____

© www.MathGeekMama.com

5.

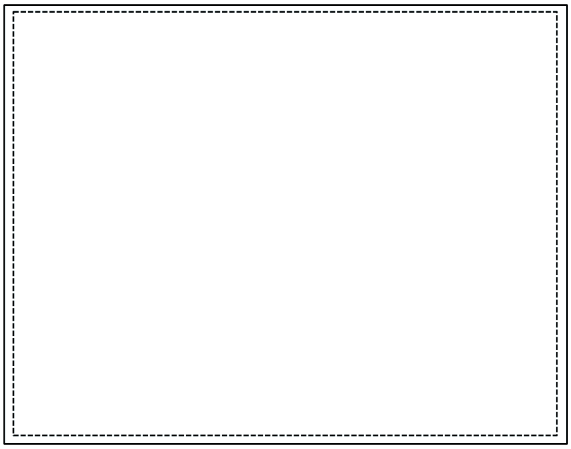

Perimeter: _____ Area = _____

6.

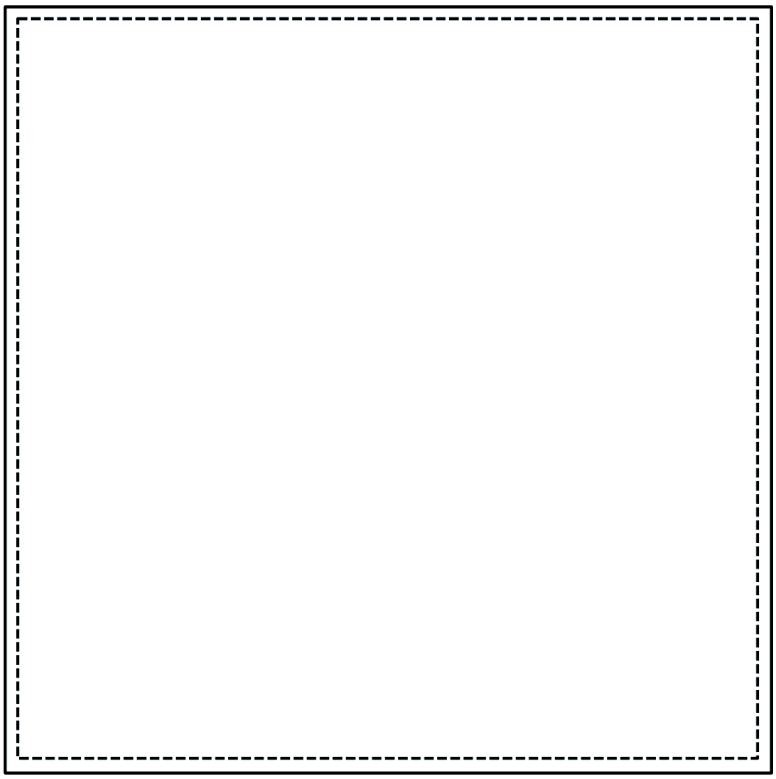

Perimeter: _____ Area = _____

© www.MathGeekMama.com

7.

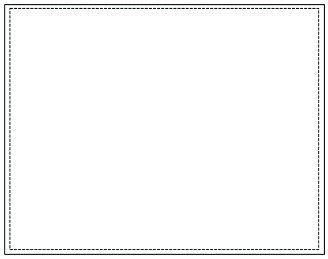

Perimeter: _____ Area = _____

8.

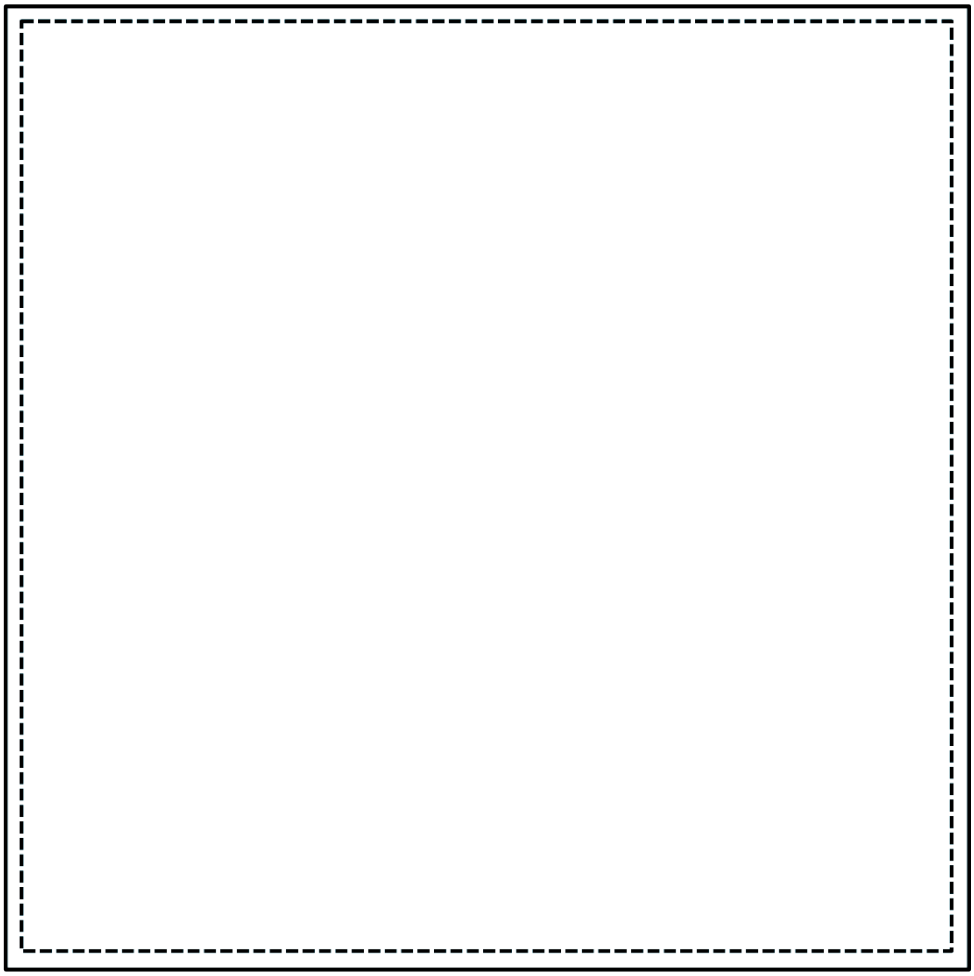

Perimeter: _____ Area = _____

© www.MathGeekMama.com

Thank you for downloading this resource from

www.MathGeekMama.com!

I sincerely hope you find this resource to be helpful and enjoyable for you and your students! I only ask that you abide by Math Geek Mama's terms of use, as this resource is intended for personal use in the home or classroom only. **Please do not link directly the pdf file, edit the resource in any way, store them on your website, or print this resource to sell/distribute to others.**

If you enjoyed this resource, I'd love to connect with you at my website, TpT store or on facebook, twitter or pinterest!

All clip art and fonts courtesy of:

Brittney Murphy Design